Name: _____ **Class:** _____ **Class no.:** _____ **Date:** _____

A. Connect the dots in numerical order and colour the pictures. Then circle the correct name.

1.

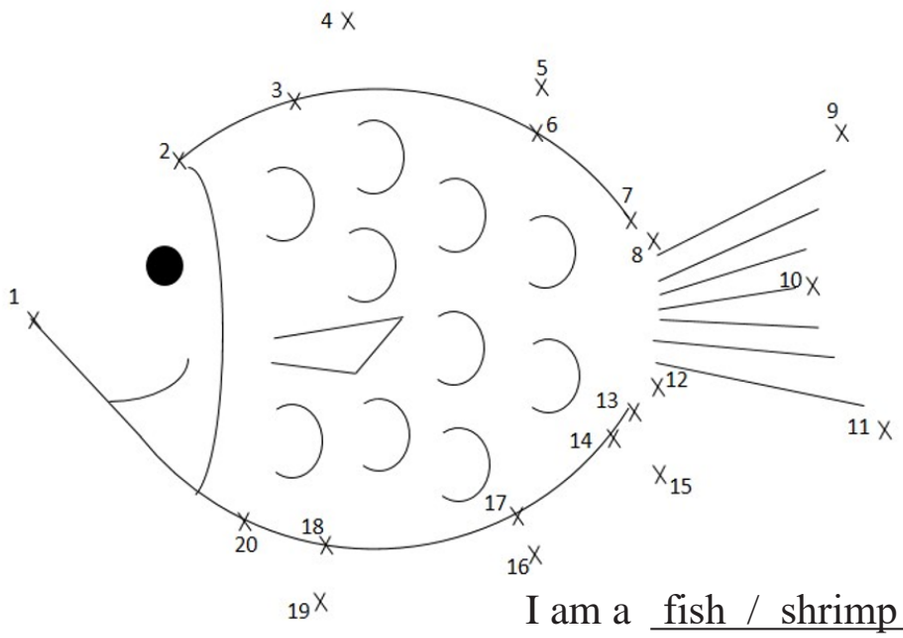

Fisheries Hall

I am a fish / shrimp

2.

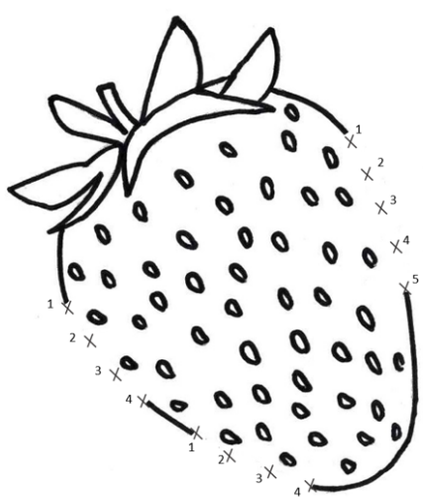

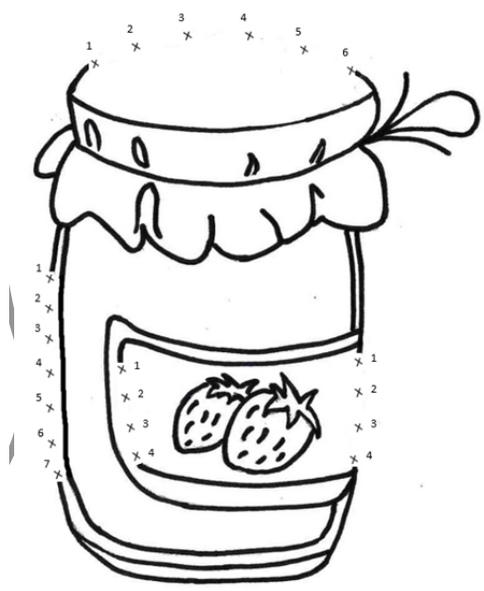

Agriculture Hall

I am a tomato / strawberry

I am a bottle of ketchup / strawberry jam

3.

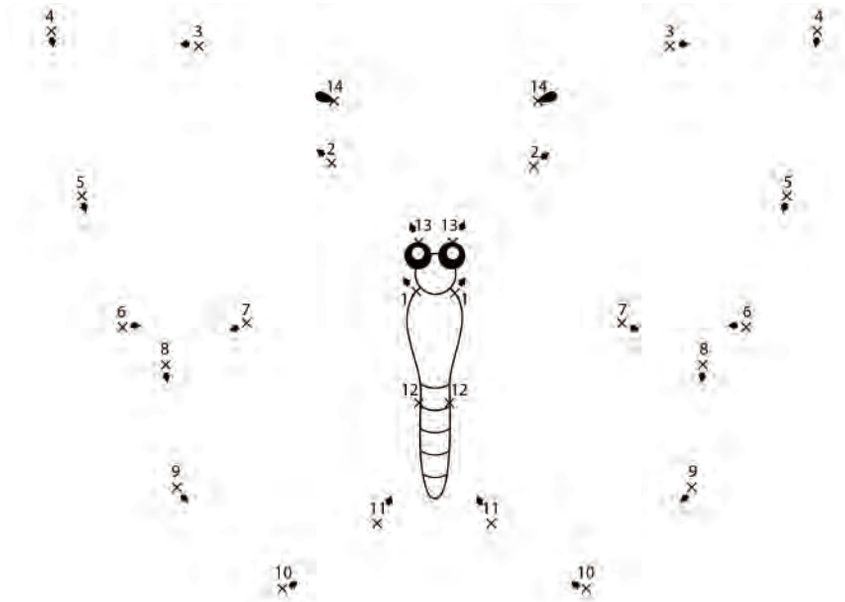

Insectarium

I am a dragonfly / butterfly

4.

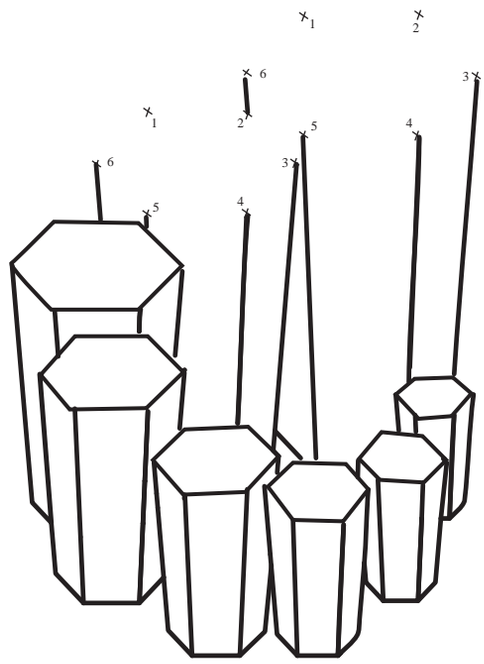

Geopark Visitor Centre

It is a triangular / hexagonal rock columns

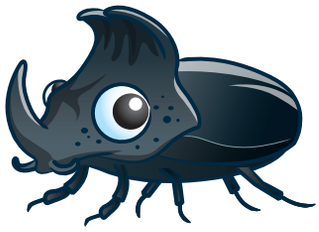

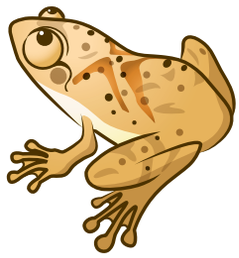

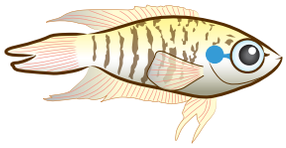

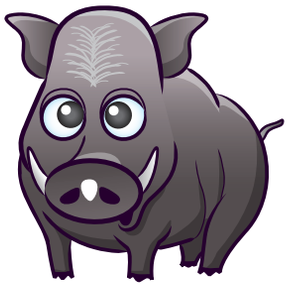

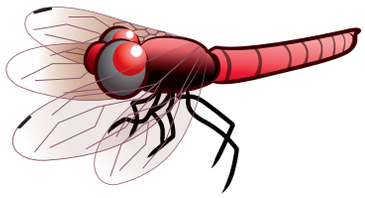

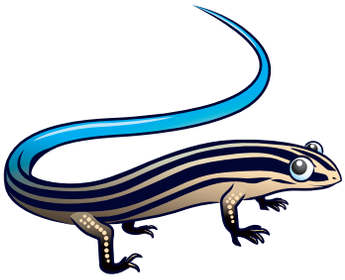

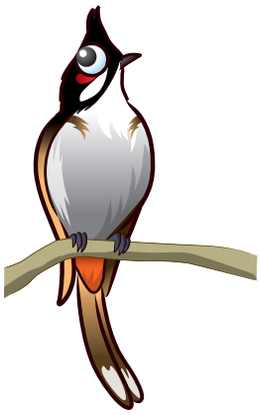

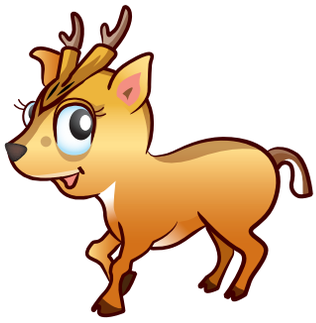

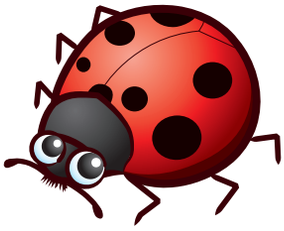

B. Insects have 3 pairs of legs and 2 pairs of wings. Please circle the insects and use 「➔」 to point out their wings.

There are ____ insects.